Furthest Distance

! Which of these aircraft can travel fastest? Place a tick in the box of the one that you think can travel the fastest.

A

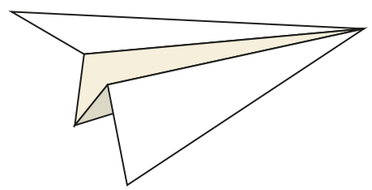

Paper aeroplane ☐

B

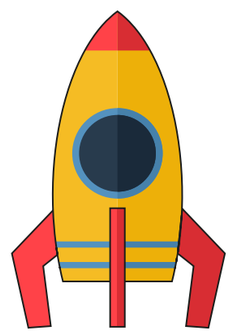

Rocket ☐

C

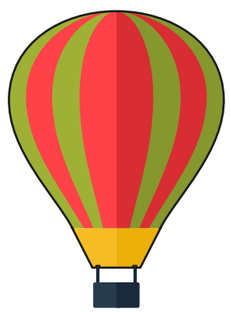

Hot air balloon ☐

D

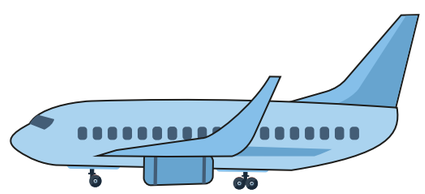

Aeroplane ☐

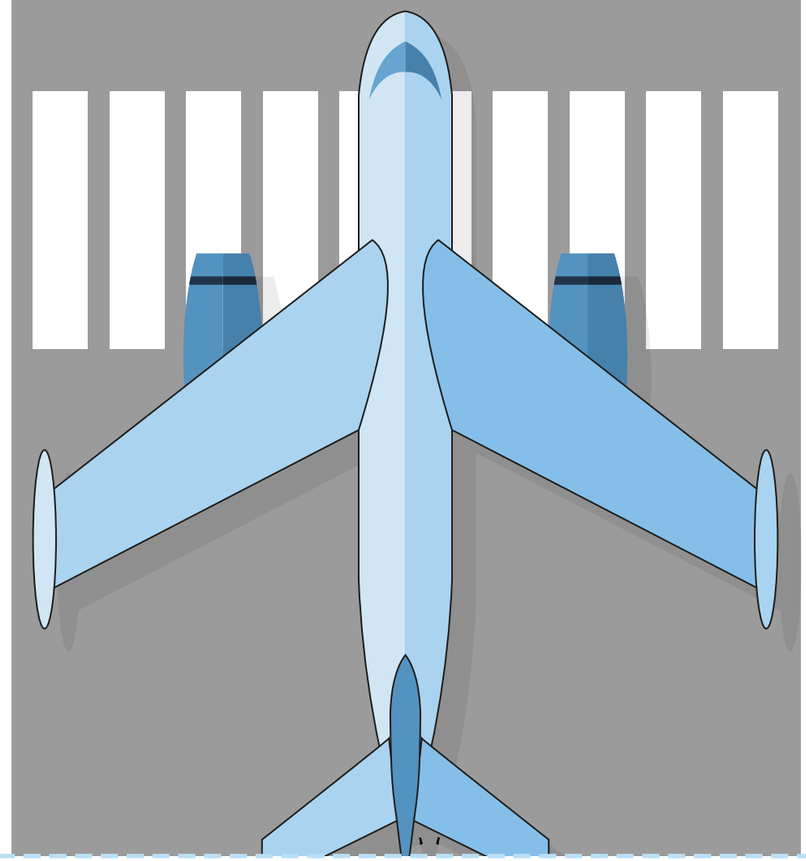

! Can you put them in order (ranging from those that can travel the slowest to those that can travel the fastest).

☐ **This can travel the slowest**

☐ **This can travel a bit faster**

☐ **This can travel much faster**

☐ **This can travel the fastest**